SUMMATIVE ASSESSMENT 1 – JANUARY 2022

SOCIAL STUDIES - VI CLASS

MODEL PAPER

(Max. marks-80) **Time: 2-45 minutes**

INSTRUCTIONS:

1. **Question paper contains Part A& B**
2. **Part A answers should be written on the white paper.**
3. **Part B should be enclosed**
4. **No choice in I & II sections**
5. **In Section –III, there is internal choice**

PART-A

SECTION –I

Note: 1. Answer all the questions. **4x2=8 M**
2. Each question carries 2 marks

1. What is a landform?
2. What are the components of a map?
3. How many planets are there in the Solar system?
4. What is a Globe?

SECTION II

Note: 1. Answer all the questions.
2. Each question carries 4 marks **5X4=20M**

5. " Physical and climate features determine the economic activities of a region"-Explain
6.

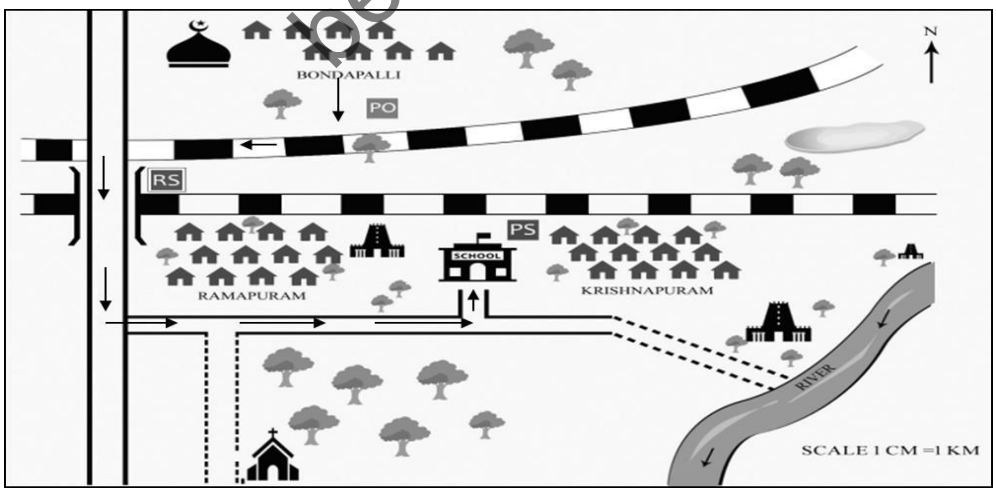

Observe the given picture and answer the questions.

A. What is there in the North-westcorner?
B. What do you mean by 'PO'?

bestsocialteacher.com

7.

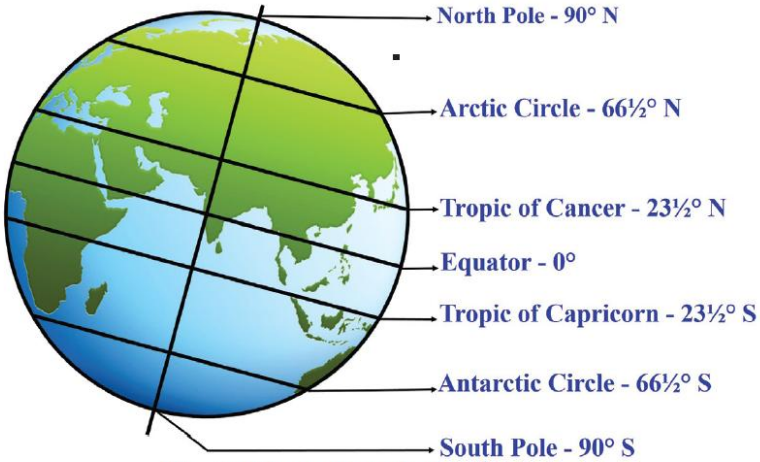

Fig. 2.5 Important Latitudes

A. Which is the longest latitude among latitudes?

Study the following graph and answer the following questions.

B. What is the latitudinal value of Arctic circle?

8. List out the products of the forests.
9. What happens if the Earth does not rotates ?

SECTION III

Note: 1. Answer all the questions. 4X8=32
2. Each question carries 8 marks
3. There is internal choice in each question,write any one of them.

10. What tools do you use for cutting fruits? What would they be made of?

OR

Why is agriculture a profitable trade in plains? Explain.

11. Explain the need of symbols in preparing maps.

OR

If India has day, it is night in America. What is the reason for this difference.

12. "The Sun is the ultimate source of heat and light for the Solar system".
In ancient times people worshipped the Sun as God. At present also some people are worshipping the Sun. Why they are doing so? Give reasons.

OR

Write about the impact of carona on education.

13. A) Locate the following in the given outline map of Andhra Pradesh

Group A

a. River Godavari b. Amaravathi c. Srikakulam d. Kolleru lake

OR

Locate the following in the given outline map of World

Group B

a. Europe b. Pacific Ocean c. Asia d. Arctic Ocean

bestsocialteacher.com

PART-B

Note: 1.Each question carries 1 mark. 20x1=20

2. Answer all questions

14. __ soils have high content of lime and salts. ( )

A) black B) laterite C) saline D) sandy

15. Plateau: anatapuram:: Plain : ? ( )

A) Krishna B) Kadapa C) Chittoor D) Kurnool

16. The early people covered their bodies with- ( )

A. Skins of animals B. cotton and woollen clothes C. leaves D. both skins and leaves.

17. The people who regularly move from place to place are called ( )

A. Nomads B. villages C. Caravans D. Eskimos

18. A compass is used ____ ( )

A) To show symbols B) To find the main direction C) To measure distance D) To find height

19. Physical maps do not show this feature… ( )

A) Plains B) Oceans C) Deserts D) Rainfall

20. The longest latitude ( )

A) Tropic of Cancer B) Tropic of Capricorn C) Equator D) Arctic circle

21. Christmas is celebrated in summer in : ( )

A) Japan B) Australia C) India D). Pakistan

22. A globe shows the ( )

A) Oceans B) Water and MassesC) The shape of the Earth D) All the above

23. Our Earth has only one natural satellite that is … ( )

A) Moon B) Jupitar C) Mars D) Sun

24. Pole Star indicates the ……. Direction ( )

A) North B) South C) East D)West

25.

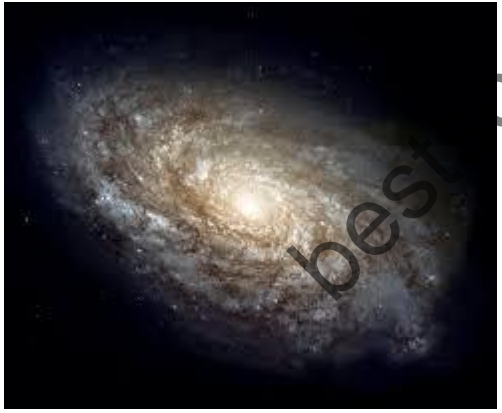

Identify the picture shown below ( )

A) Venus B) Earth C) Mercury D) Galaxy

bestsocialteacher.com

26.

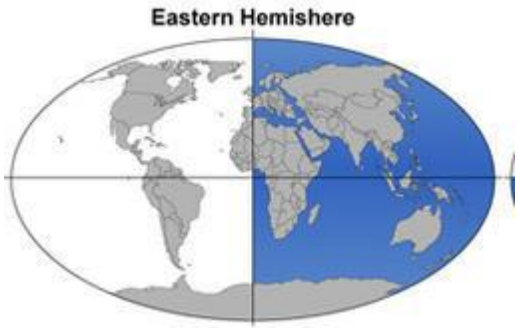

Find the continent which is not in the Eastern Hemisphere( )

A) Asia B) North America C) Europe D) Australia

27. Which continent is completely in western hemisphere ( )

A) Asia B) North America C) Europe D) Australia

28. In which Continent does India located? ( )

A) Asia B) North America C) Europe D) Australia

29. The earliest people used to live in ( )

A. Huts B. Forests C. Caves D. Tiled houses

Study the table given below and answer the questions

Crop Season	Started in	crop	Harvested in
Salva(Monsoon Crop)	June/July	Paddy	October, November
Dalva(WinterCrop)	December	Paddy or Pulses	April/May

30. In which crop season is paddy grown heavily? ( )

A. In Monsoon season B.Dalva season C. In the months of October and November D. SalvaSeason

31. Which crop is called Winter Crop ( )

A. In Monsoon season B.Salva. C. In the months of October and November D. Dalva

32. When is Salvaharvested? ( )

A. In Monsoon B.December-january C. In the months of October and November D. March-April

33. In which crop season only paddyand pulses sown ( )

A. In Monsoon season B.Salva. C. In the months of October and November D. DalvaSeason

bestsocialteacher.com